Fruit and Vegetable Weighing

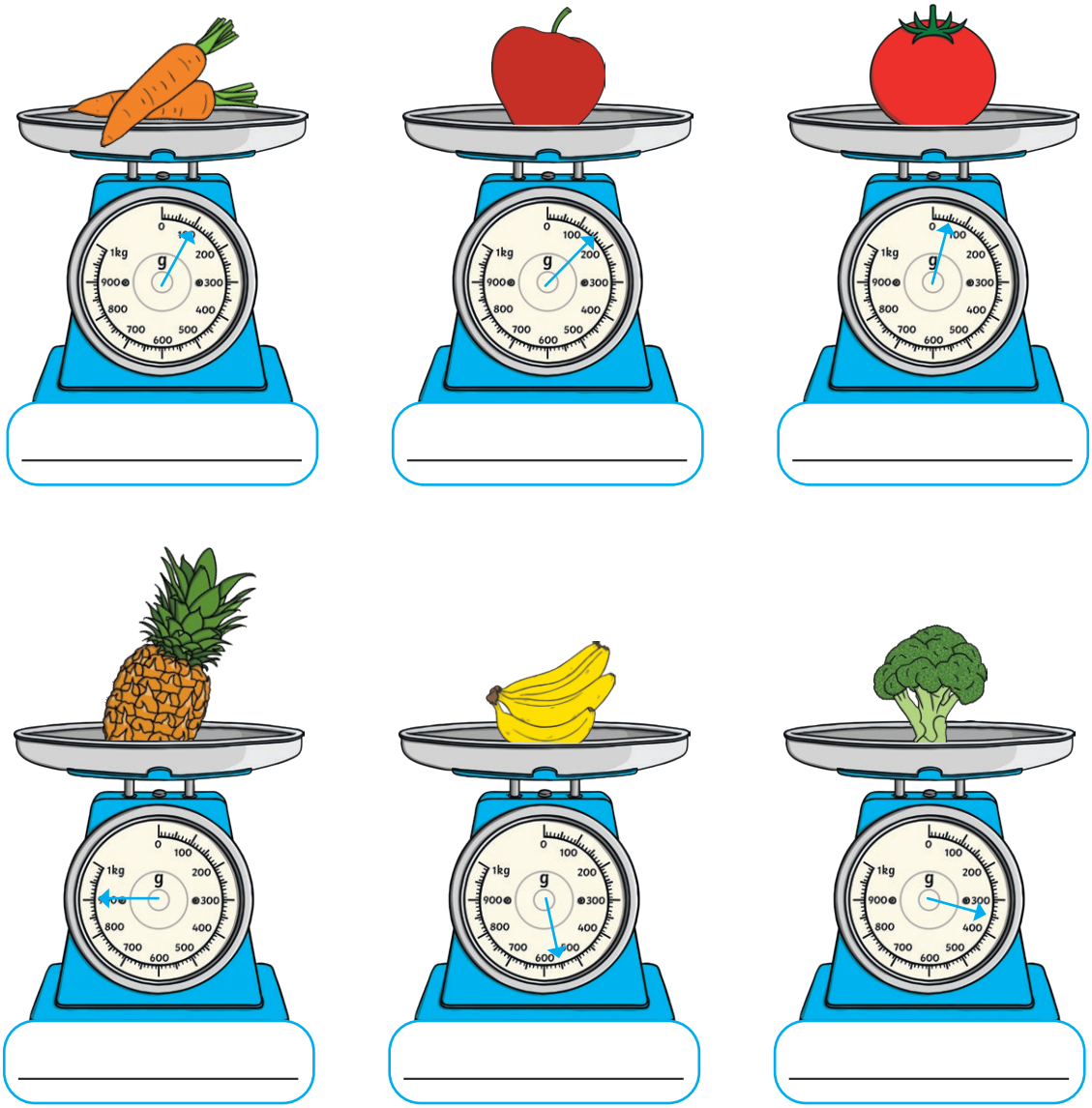

Read the scales and write down how much each item weighs.

1. Which item weighed the least? How much did it weigh?

_____ _____

2. Which item weighed the most? How much did it weigh?

_____ _____